Find durations of time

1

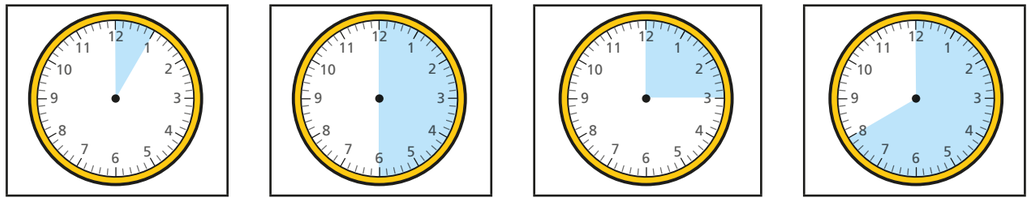

Match the durations on the clocks to the labels.

15 minutes	40 minutes	5 minutes	half an hour

2

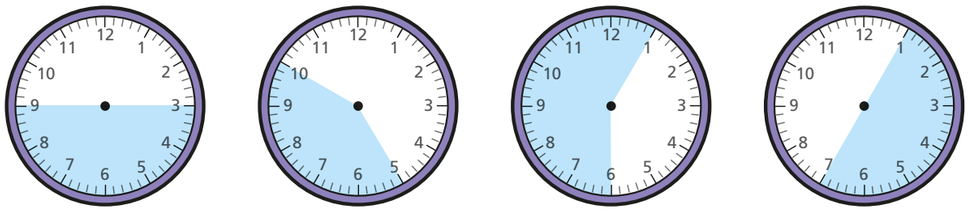

Tick all the clocks that show a 30-minute duration.

Talk to a partner about what you notice.

3

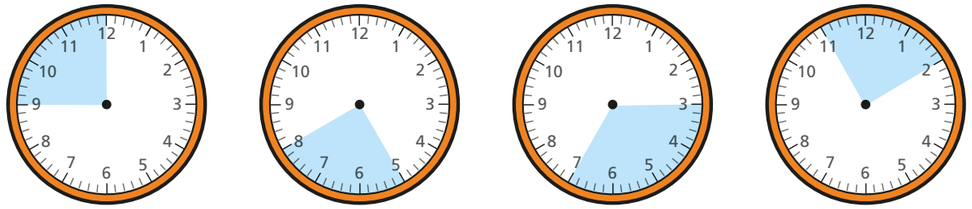

Tick all the clocks that show a 15-minute duration.

4

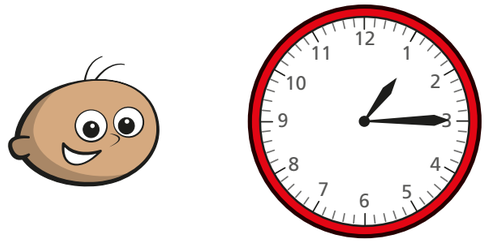

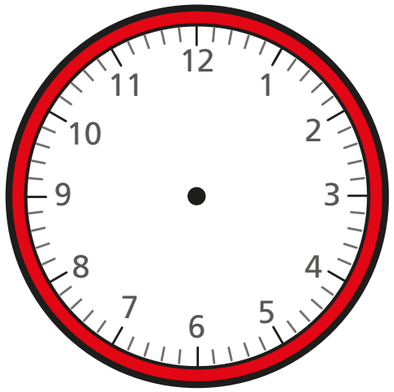

Tommy sat down to play a game at quarter past 1

The game took 20 minutes.

Draw the hands on the clock to show what time the game finished.

© White Rose Maths 2020

5 The table shows information about some children's journeys to school.

Name of child	Left home	Arrived at school	Journey time
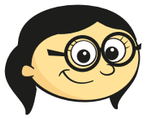 Annie	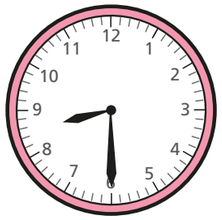	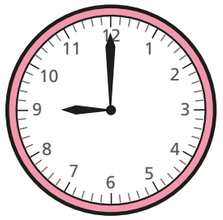	30 minutes
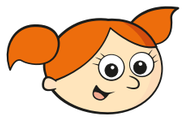 Alex	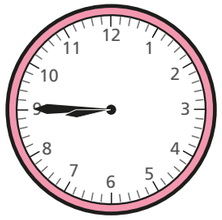	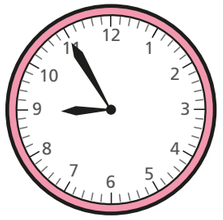	
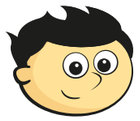 Jack	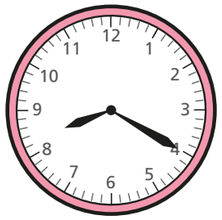	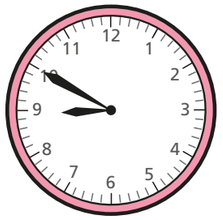	
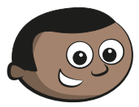 Mo	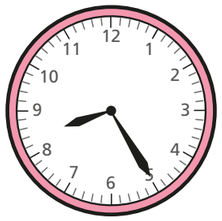	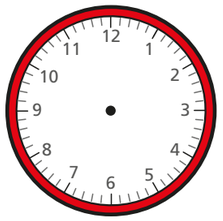	20 minutes
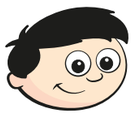 Dexter	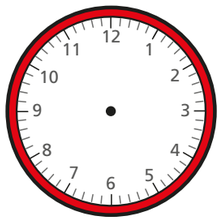	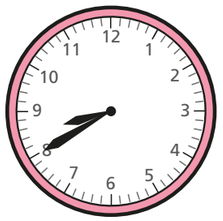	15 minutes

a) Complete the table.

b) Is each statement true or false?

Circle your answers.

Annie arrived at school first.	**true**	**false**
Jack left home first.	**true**	**false**
Mo and Dexter left home at the same time.	**true**	**false**
Annie left home before Jack.	**true**	**false**
Alex arrived at school after Jack.	**true**	**false**

Make up your own true or false question about the table to test your partner.

6

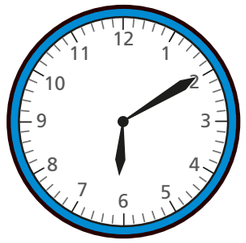

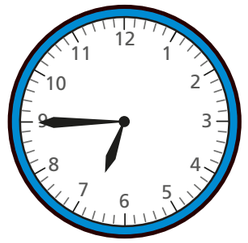

Whitney watched TV from 10 past 6 until quarter to 7

How long did she spend watching TV?

☐ minutes

© White Rose Maths 2020